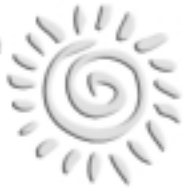

Show Addition

Directions: Write a number sentence to go with each picture.

1.

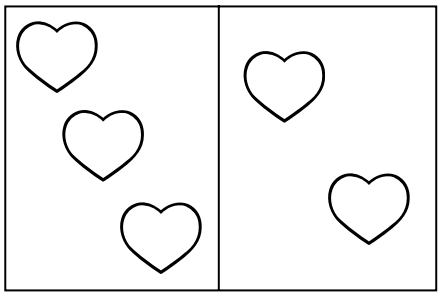

____ + ____ = ____

2.

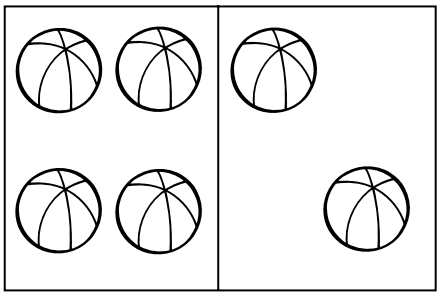

____ + ____ = ____

3..

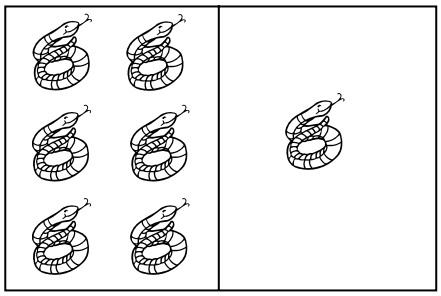

____ + ____ = ____

4.

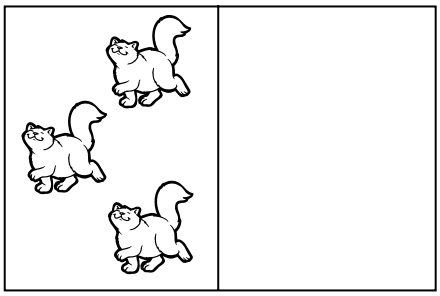

____ + ____ = ____

5.

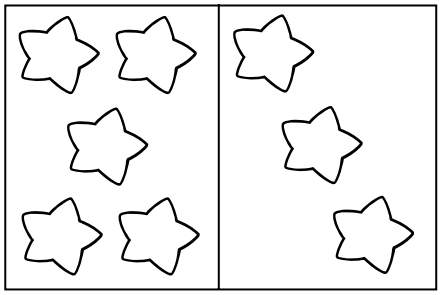

____ + ____ = ____

6.

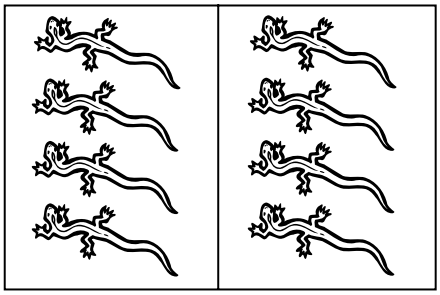

____ + ____ = ____

 ©Teacher Created Resources, Inc.

More Package Math

Directions: Complete each problem. The answer will be a clue to the present inside. Write the present on the line under each package.

1. 6
   + 5
   _____

2. 4
   + 8
   _____

3. 16
   – 3
   _____

4. 15
   – 5
   _____

5. 7
   + 7
   _____

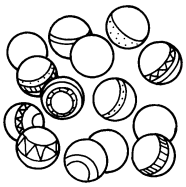

Marbles

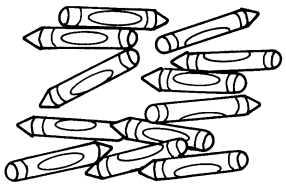

Crayons

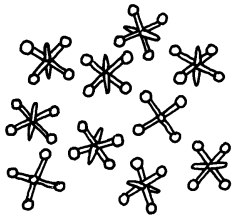

Jacks

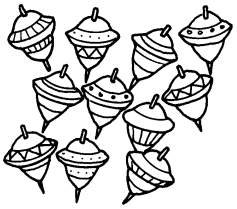

Tops

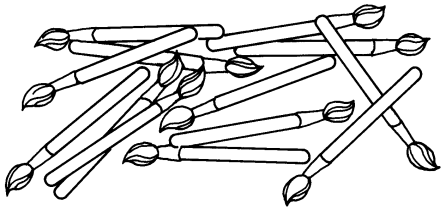

Paintbrushes